MENTAL ABILITY

1.

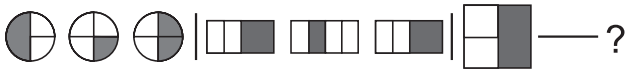

Select the correct option.

(1) 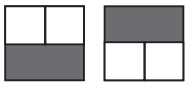

(2) 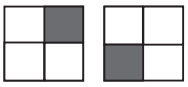

(3) 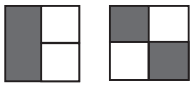

(4) 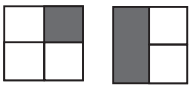

2. Seema is younger than Reena. Tina was born after Seema. Reena is older than Tina. If the first two statements are true the third statement is

(1) True
(2) False
(3) Can't say
(4) The statements are incorrect

3. Which letter replaces the question mark?

(1) D
(2) L
(3) K
(4) E

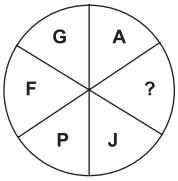

4. In which figure four balloons are shaded?

(1) 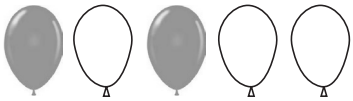

(2) 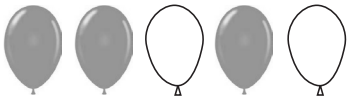

(3) 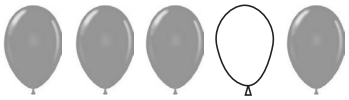

(4) 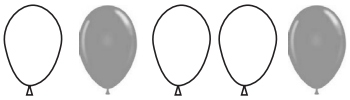

5.

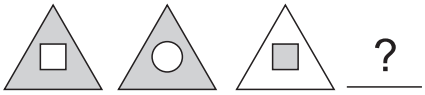

Which figure will come next in the given pattern?

(1) 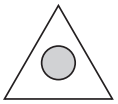

(2) 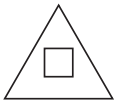

(3) 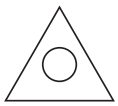

(4) 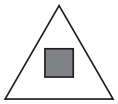

6.

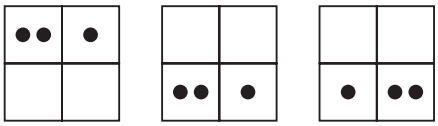

Which figure will come next in the given pattern?

(1) 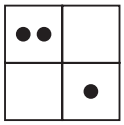

(2) 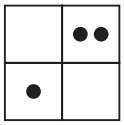

(3) 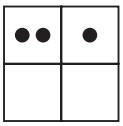

(4) 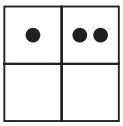

7. Which number should come next in the given series?
10, 100, 1000, ...

(1) 10000 (2) 20000
(3) 30000 (4) 40000

8. Which letter comes next in the given sequence?
A, C, F, J, _____ ?

(1) N
(2) O
(3) P
(4) M

9. Which word does not belong to the group in the given question?

(1) Bed
(2) Table
(3) Table cloth
(4) Vase

10.

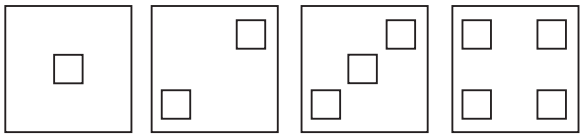

Which figure will come next in given pattern?

(1) 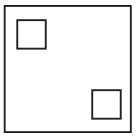

(2) 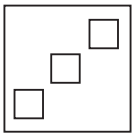

(3) 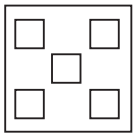

(4) 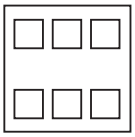

Class 2	
Q.no	**Answer**
1	4
2	1
3	3
4	3
5	1
6	4
7	1
8	2
9	1
10	3