# MENTAL ABILITY

**1.**

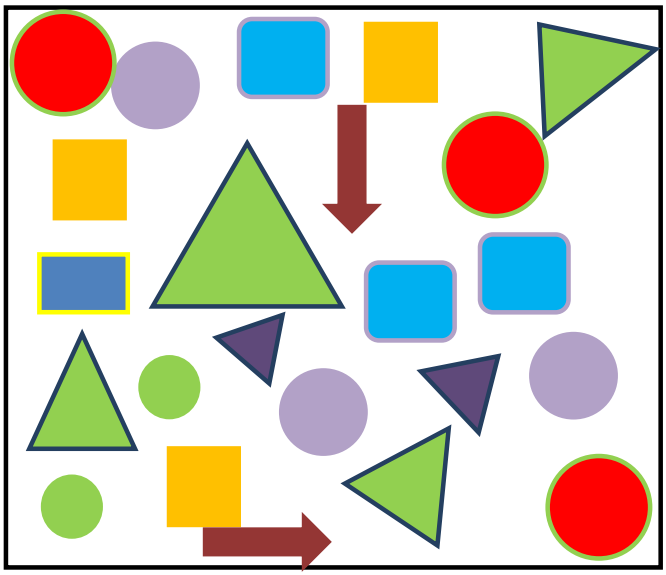

How many TRIANGLES are there?

(1) 3 (2) 1

(3) 2 (4) 6

**2.**

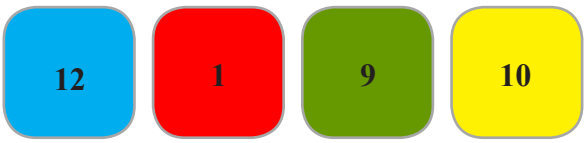

Which colour box has the largest number?

I II III IV

(1) I (2) II

(3) III (4) IV

**3.**

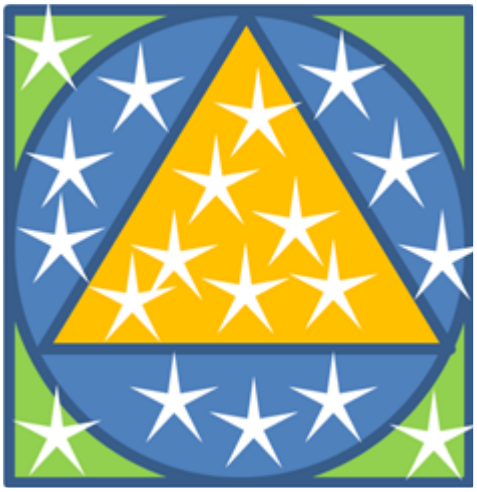

How many stars are there in triangle?

(1) 9 (2) 7

(3) 10 (4) None of these

**4.**

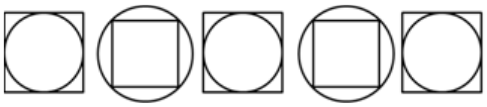

Complete the pattern:

(1) 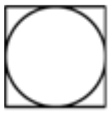 (2) 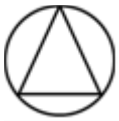

(3) 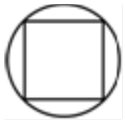 (4) 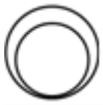

**5.** Which option is not an example of circle?

(1) Bangle 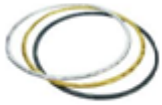

(2) Ring 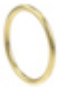

(3) Door 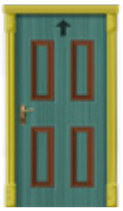

(4) Button 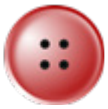

**6.** Which is tallest among options below?

(1) 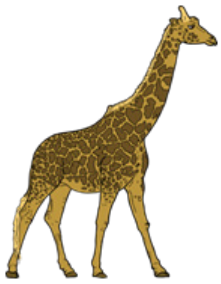 (2) 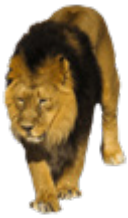

(3) 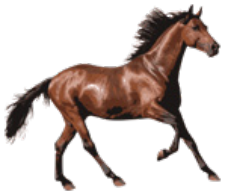 (4) 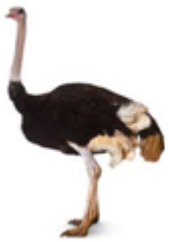

**7.** Find the missing numbers.

10, 11, 12, 13, 14, 15, 17, 18, 20

(1) 12 and 15 (2) 13 and 11

(3) 14 and 16 (4) 16 and 19

**8.**

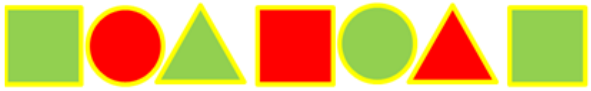

Complete the pattern:

(1) 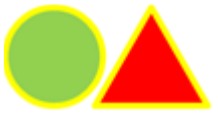

(2) 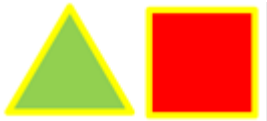

(3) 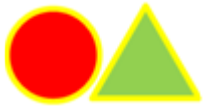

(4) None of these

**9.**

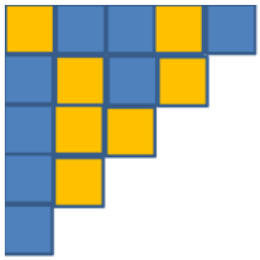

How many dark shaded squares are there?

(1) 5 (2) 8

(3) 23 (4) None of these

**10.** Which of the shapes below is a cylinder?

(1) 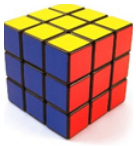

(2) 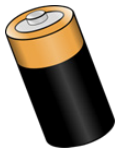

(3) 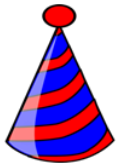

(4) 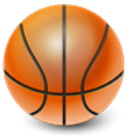

| Class 1 | |
|---|---|
| **Q.no** | **Answer** |
| 1 | 4 |
| 2 | 1 |
| 3 | 2 |
| 4 | 3 |
| 5 | 3 |
| 6 | 1 |
| 7 | 4 |
| 8 | 3 |
| 9 | 2 |
| 10 | 2 |